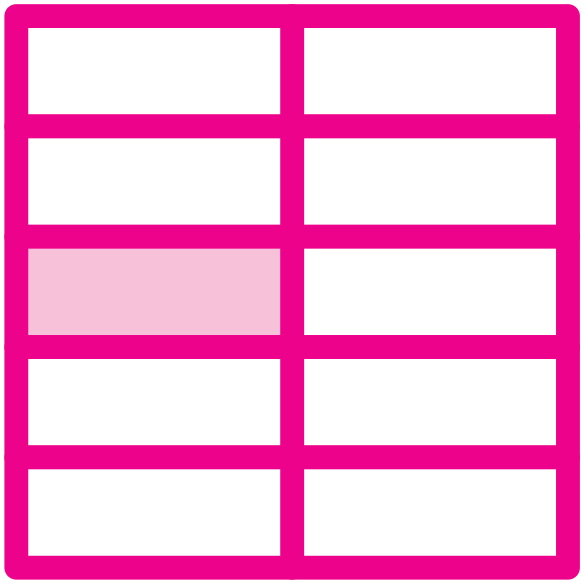

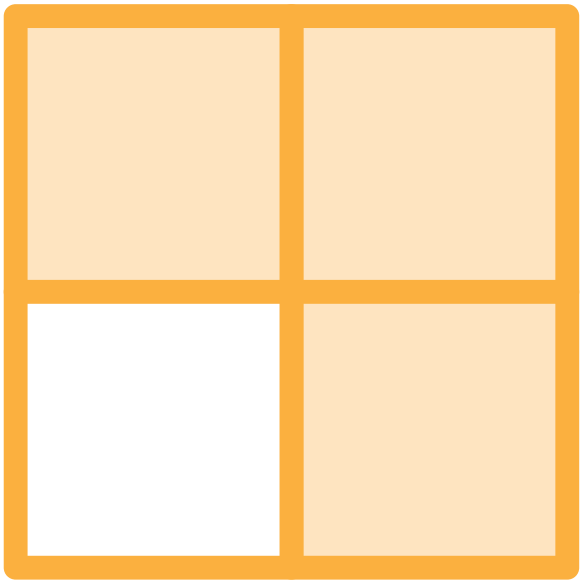

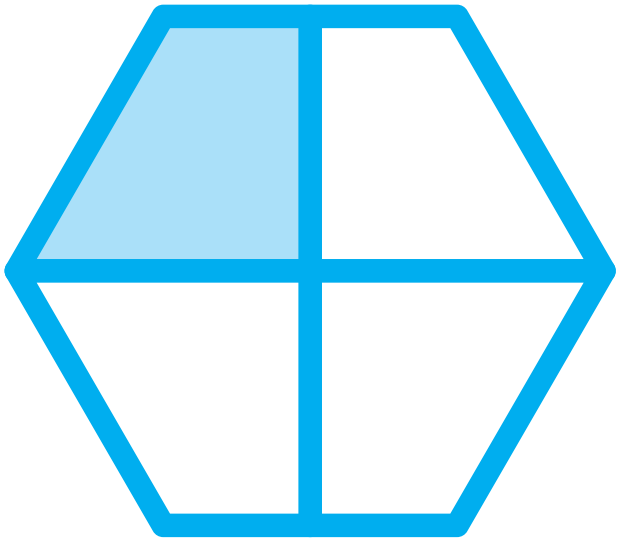

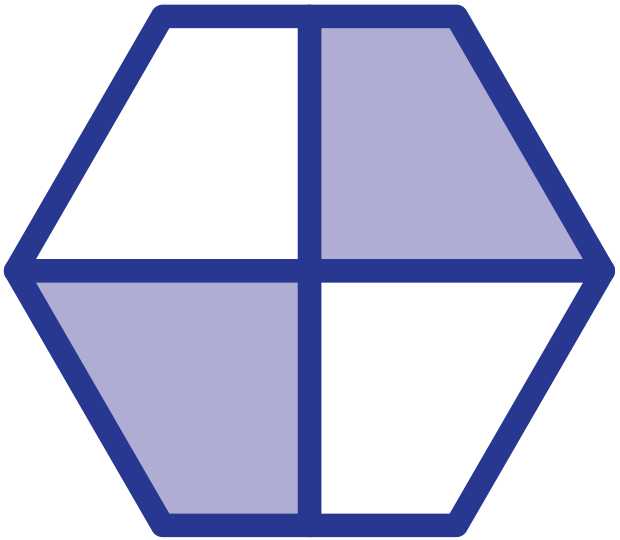

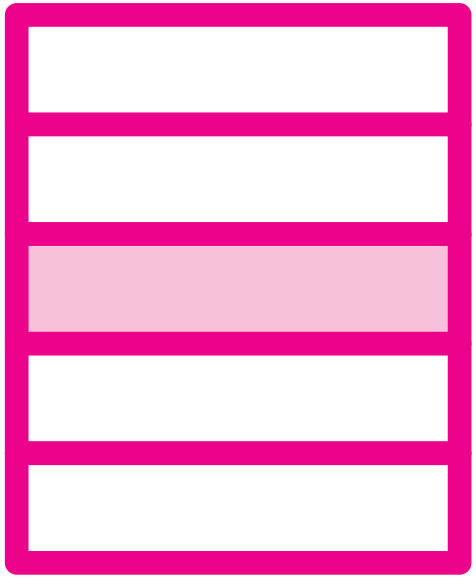

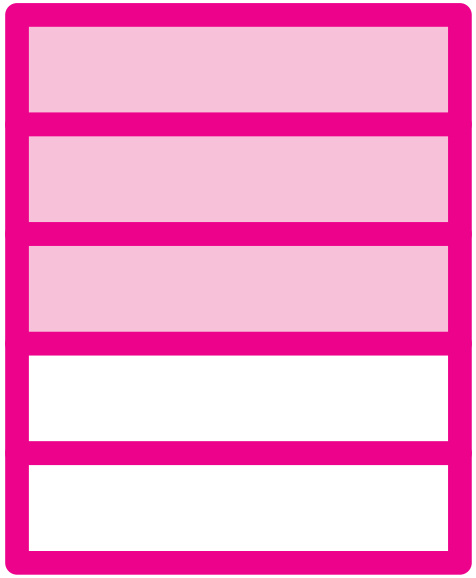

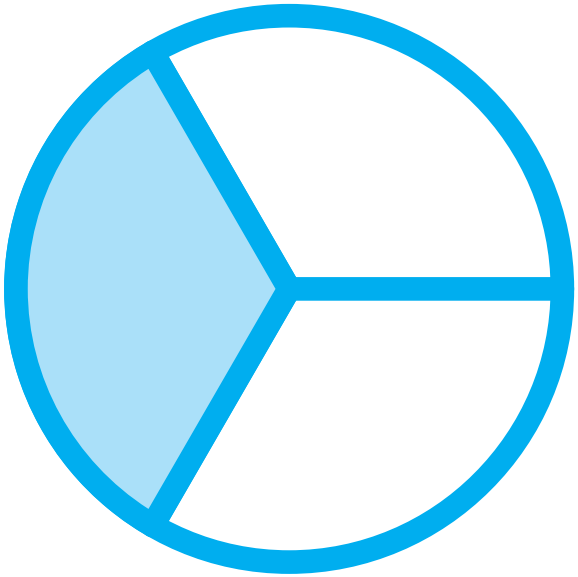

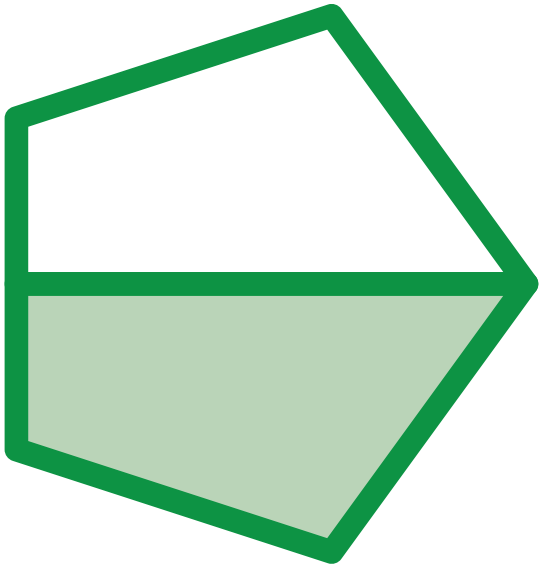

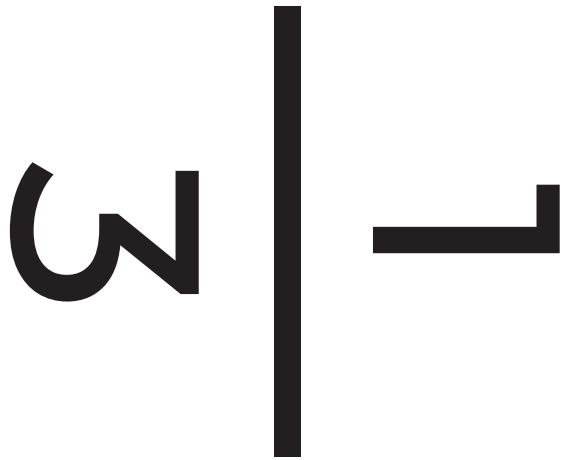

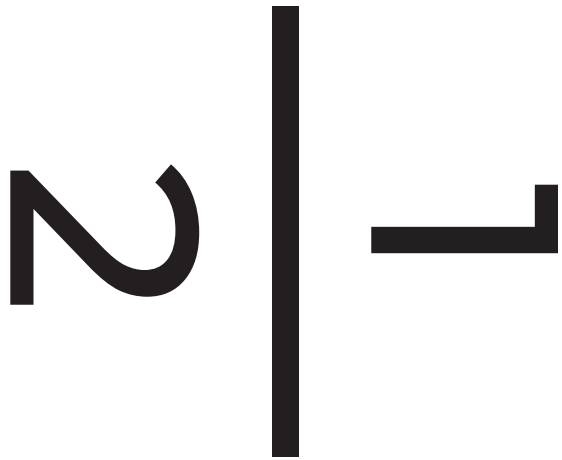

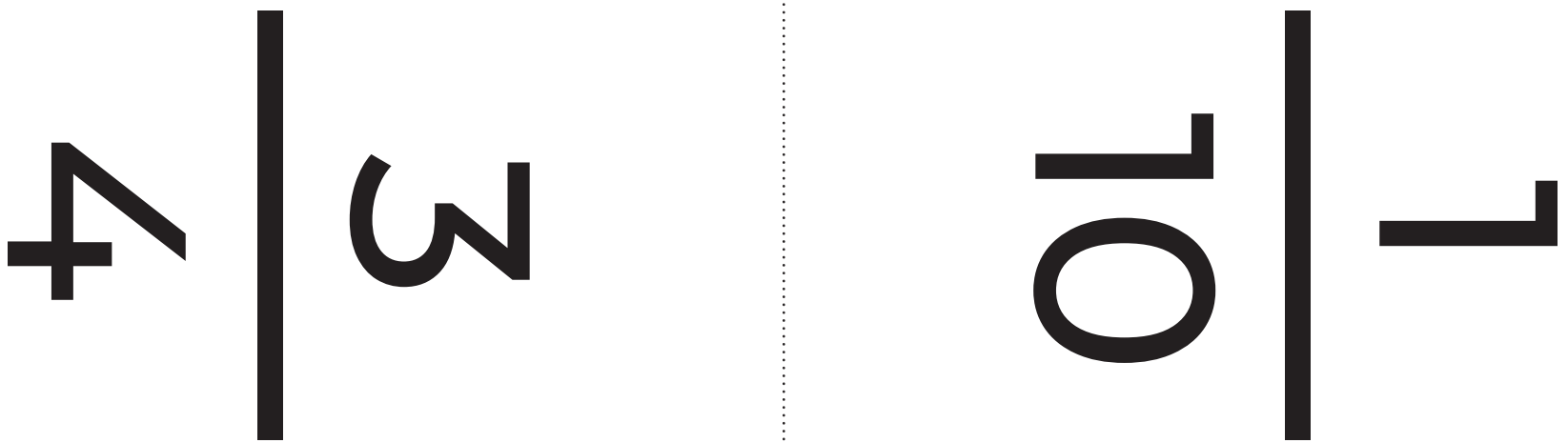
ㄱ
ㅇ

ㅋ
ㅎ

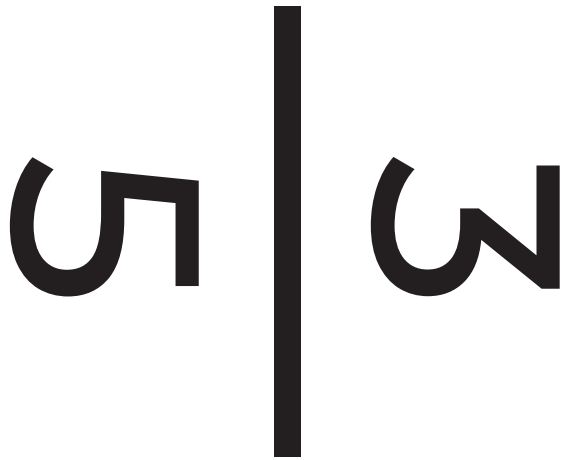

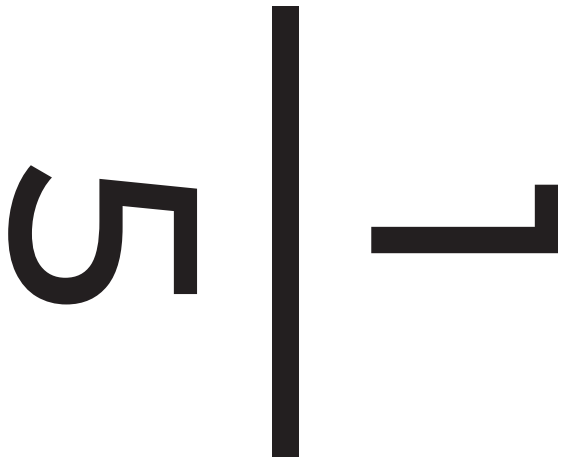

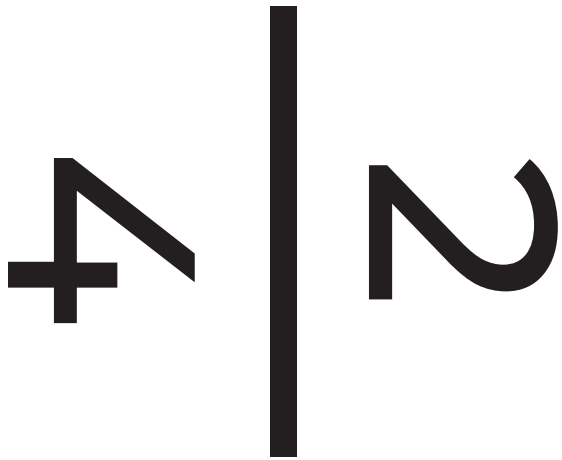

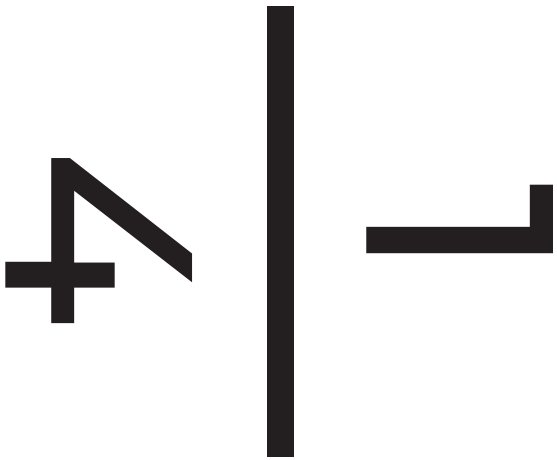

0,25

0,5

Ž List pro žáky

0,75

0,2

Najdi správnou trojici

IR04

Ž List pro žáky

0,6

0,33...

IR04 Najdi správnou trojici

0,5

1,0